Subject: Mathematics

Level: Infant One

Strand: Number

Topic: Number Concepts – Ordinal Numbers

Key Points:

- Numbers can be listed in order e.g. first, second, third…last
- First (1st) is position number 1 in a race or a competition, second (2nd) is position number 2 or the one that comes after the first, third (3rd) comes next, then fourth (4th), fifth (5th) ….

Let us look at these 10 children as they stand in a line. We see that Ana is 1st, Sam is 2nd Tom is 3 rd. and we can continue to tenth. They are standing in order.

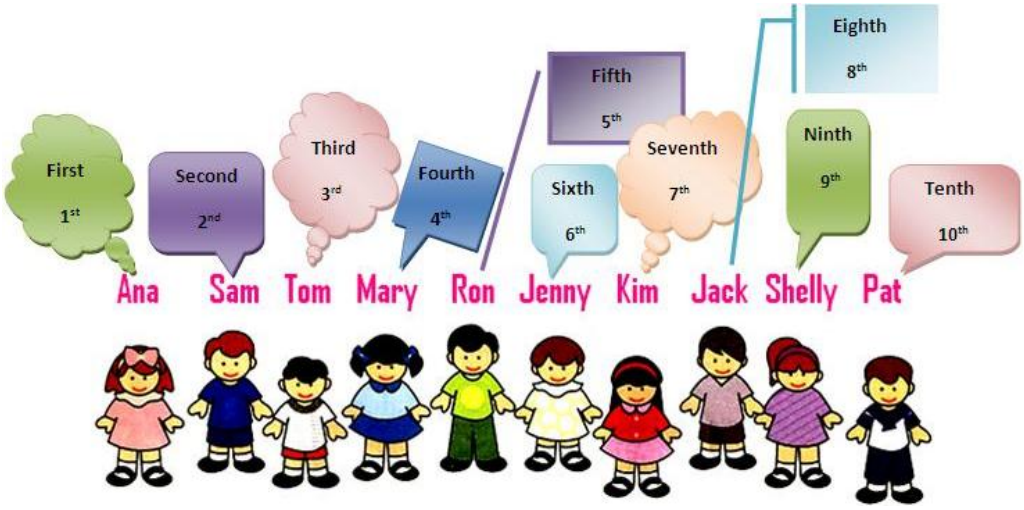

We can also place objects in positions 1st, 2nd, 3rd, 4th, 5th ….

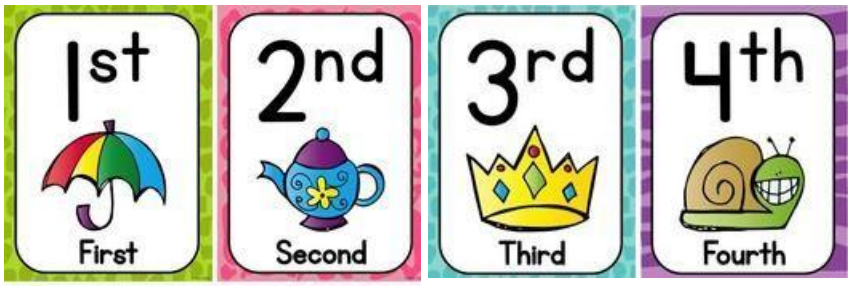

Activity 1

a.

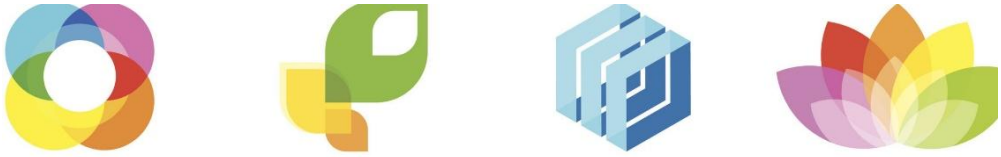

Look at the pictures below.

Put in **1st, 2nd, 3rd** and **4th** in the spaces below each picture to show its position.

--- --- --- ---

b**. Circle** the **2nd** picture

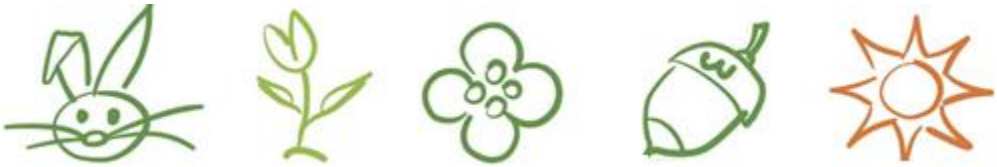

Complete the statements below, using **1st, 2nd, 3rd, 4th or 5th**.

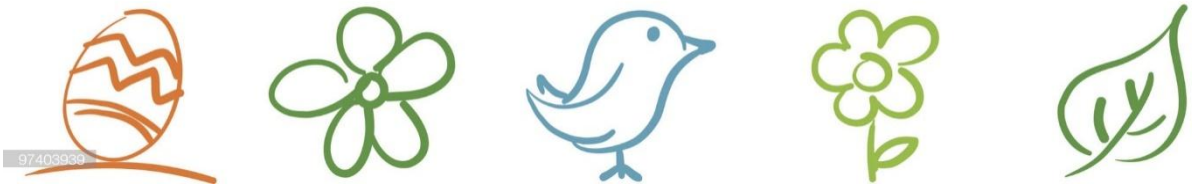

c.

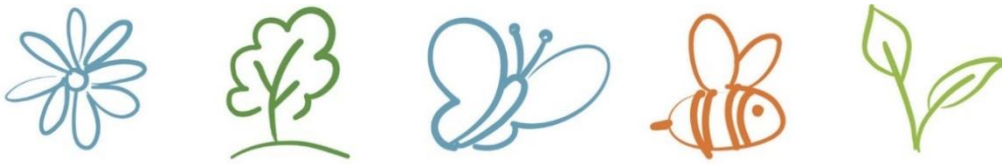

The bird is the _____ picture.

d. The _____ and _____ pictures are **green** in colour.

ACTIVITY 2

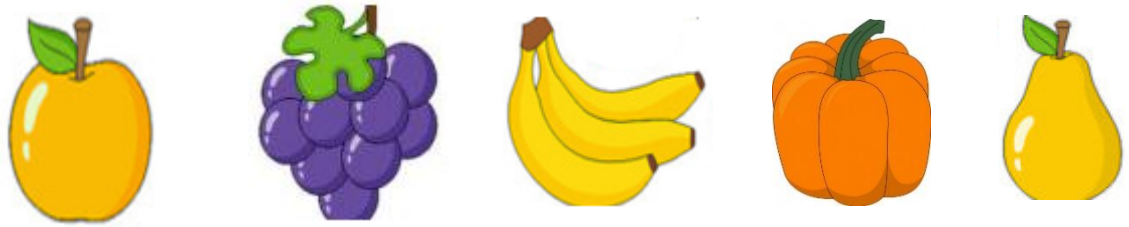

Draw a line to match the following with its correct position or place.

3rd 5th 2nd 1st 4th

ACTIVITY 3

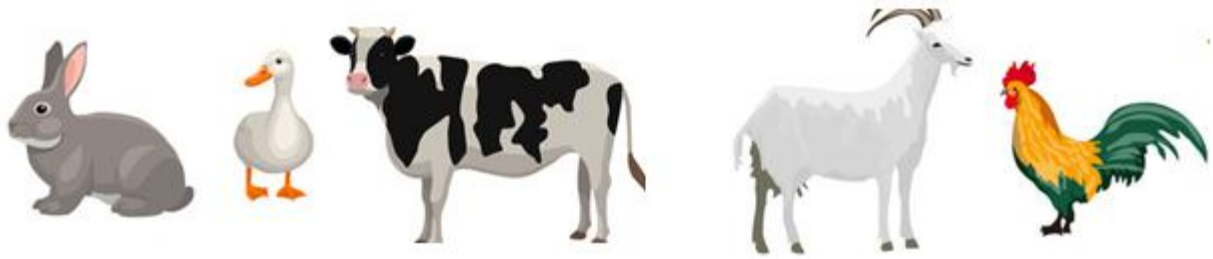

Let us place these animals correctly. Starting with the rabbit, I will say it is **1st.**

Then the cow is **----------,** the chicken is **----------**

The duck is ---------- and the goat is ----------

ANSWER KEY

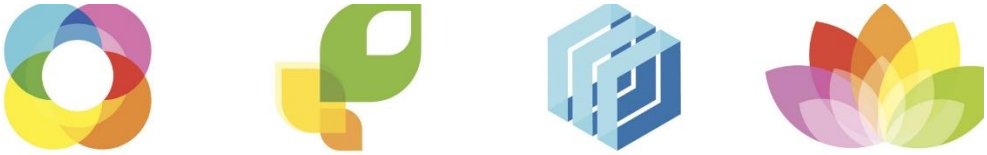

Put in **1st, 2nd, 3rd** and **4th** in the spaces below each picture to show its position.

1st **2nd** **3rd** **4th**

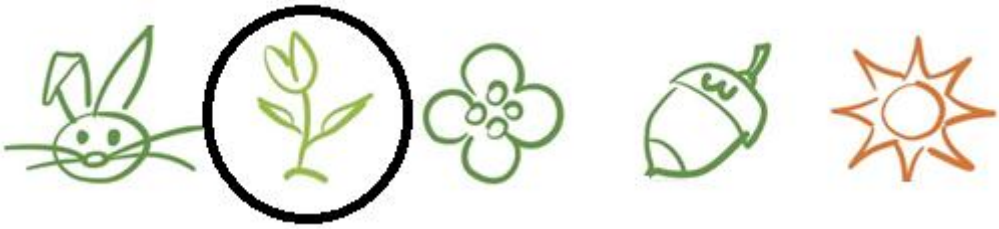

b**. Circle the 2nd picture**

c.

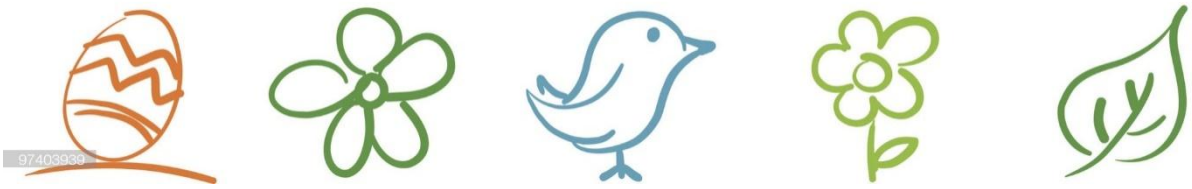

. Complete the statements below, using : (**1st, 2nd, 3rd, 4th or 5th**)

The bird is the 3rd picture

d.

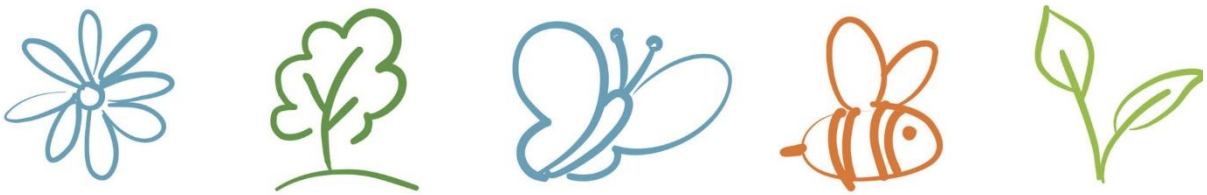

The 2nd and 5th pictures are **green** in colour.

ACTIVITY 2

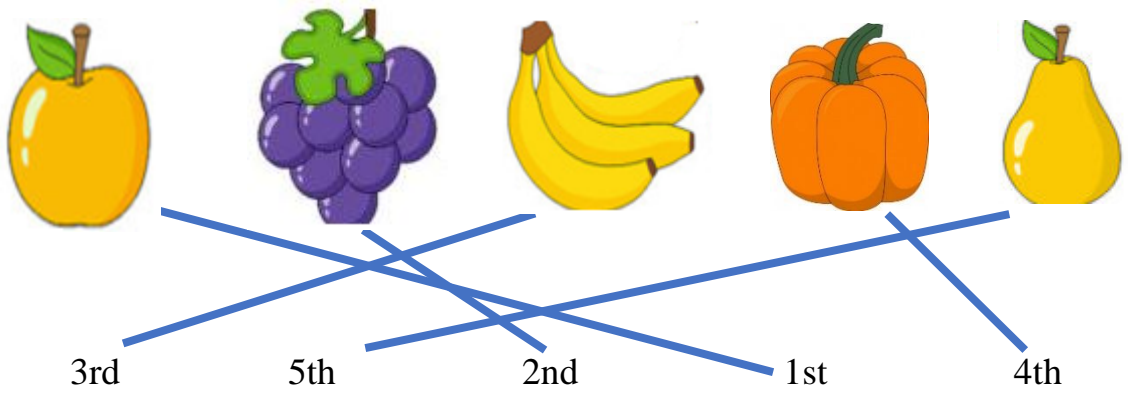

Draw a line to match the following with its correct position or place:

ACTIVITY 3

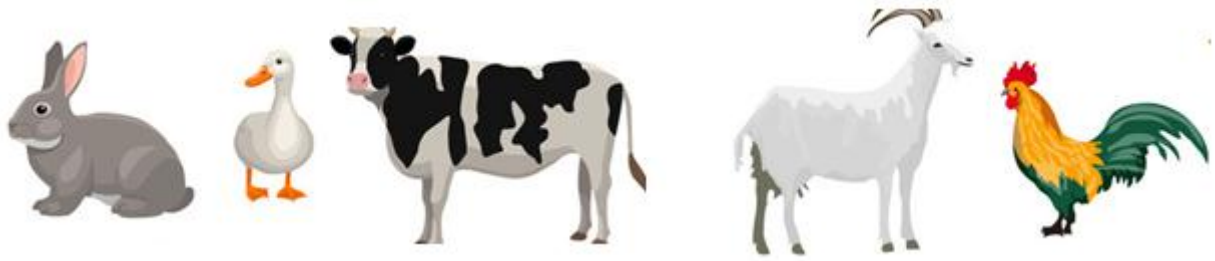

Let us place these animals correctly.

Starting with the rabbit, I will say it is **1st**

Then the cow is **3rd,** the cock is **5th**

The duck is 2nd and the goat is 4th.